Warm - Up

Put HW on your desk

1. List all 5 properties of a parallelogram.

2.

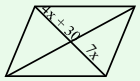

This is a parallelogram. Find X.

Dec 1-11:56 AM

DZHW

#13-16

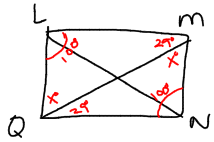

$100+x+29+100+29+x=360$

$258+2x=360$

$2x=102$

$x=51°$

$\angle LQN$

$51+29=80°$

Jan 9-7:37 AM

Unit 7: Quadrilaterals

7.3: Show that a Quadrilateral is a Parallelogram

Dec 2-8:49 AM

To Prove that a Quadrilateral is a Parallelogram...

If you can show that one of the five reasons mentioned are true then you can say that the figure is a parallelogram.

Dec 2-8:56 AM

Or....Show that this is true...

If one pair of opposite sides of a quadrilateral are parallel and congruent then the quadrilateral is a parallelogram.

Dec 2-10:39 AM

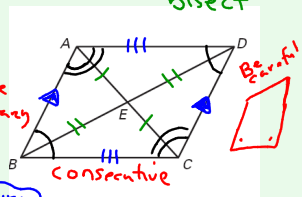

Decide whether each piece of given information alone is sufficient to prove that quadrilateral ABCD is a parallelogram.

1. E is the midpoint of AC and BD. yes diagonals bisect

2. m<ABC + m<BCD = 180°. yes! consecutive supplementary

3. AB||DC and BC ≅ DA

not same side NOT ENOUGH INFO

4. <ABC ≅ <ADC and <BAD ≅ BCD yes! BOTH opp ∠'s ≅

Dec 2-8:57 AM

On a coordinate plane, there are three methods to show that 4 points for a parallelogram:

Method 1: Show that opposite sides are parallel

Show lines have same slope $\frac{rise}{run} = \frac{\Delta y}{\Delta x}$

Method 2: Show that opposite sides have the same length

Use distance formula $d=\sqrt{(x_2-x_1)^2+(y_2-y_1)^2}$

Method 3: Show that one pair of opposite sides are congruent and parallel.

...Just choose ONE...

Dec 2-8:57 AM

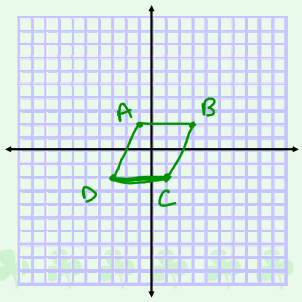

Let's Try Method 1:
Show that opposite sides are parallel.

Show that A(-1, 2), B(3, 2), C(1, -2) and D(-3,-2) are the vertices of a parallelogram.

BOTH PAIRS

Slope AD = $\frac{2}{1}$

Slope BC = $\frac{2}{1}$ yes!

Slope AB = 0

Slope DC = 0 yes!

Dec 2-8:57 AM

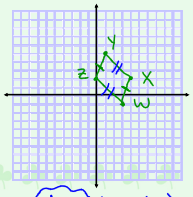

Let's Try Method 2:
Show that opposite sides have the same length.

Show that W(3, -1), X(4, 2), Y(1, 5), Z(0, 2) are the vertices of a parallelogram.

dZY (0,2) (1,5)

$d=\sqrt{(1-0)^2+(5-2)^2}$

$d=\sqrt{1+9}=\sqrt{10}$

dWX (3,-1) (4,2)

$d=\sqrt{(2+1)^2+(4-3)^2}$

$d=\sqrt{9+1}=\sqrt{10}$

yes

dXY (4,2) (1,5)

$d=\sqrt{(5-2)^2+(1-4)^2}$

$d=\sqrt{9+9}=\sqrt{18}$

dZW (0,2) (3,-1)

$d=\sqrt{(-1-2)^2+(3-0)^2}$

$d=\sqrt{9+9}=\sqrt{18}$

Dec 2-8:58 AM

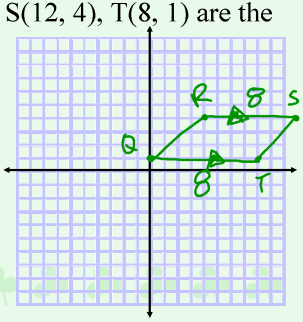

Let's Try Method 3:
Show that one pair of opposite sides are parallel and have the same length.

Show that Q(0, 1), R(4, 4), S(12, 4), T(8, 1) are the vertices of a parallelogram.

RS & QT are ||
and have
length 8
Yes!

Dec 2-8:58 AM

Try these on your graph paper by any method you choose. You must show your work to prove yes or no.

1. A(1,4), B(5 , 4) , C(6 , 1) , D(2, 1)

2. A (1, 0) B(2, 4) C(6, 5) D(5, 1)

3. A(-4, 3) B(1, 1) C(-1, -3) D(-5, -1)

Feb 4-2:56 PM

Homework: Pg 381 1-20

QUIZ next class!!!

Feb 8-1:57 PM

Feb 10-8:06 AM